7 周长

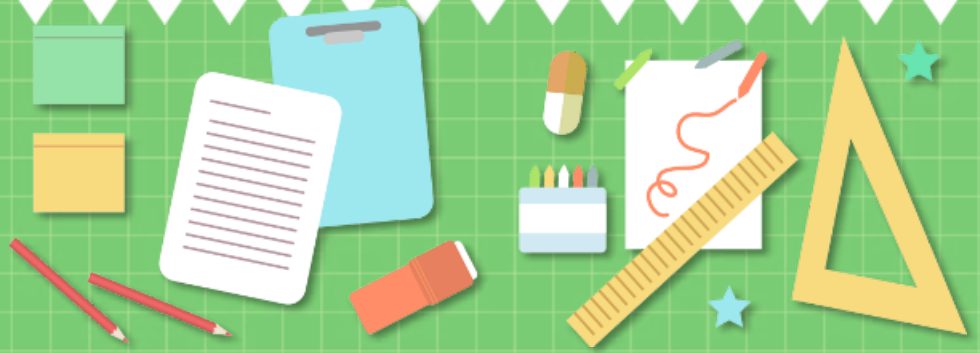

一、新课导入

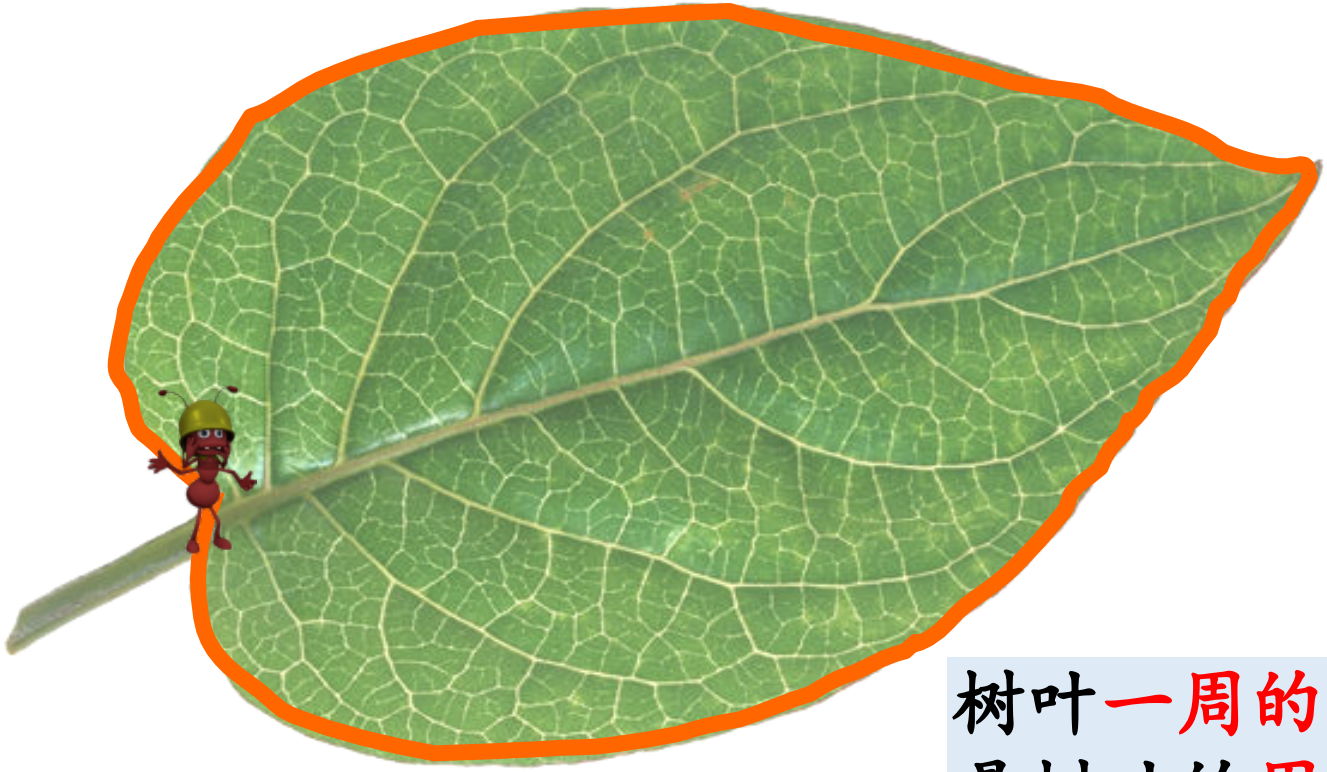

树叶一周的长度也就是树叶的周长

二、探究新知

3

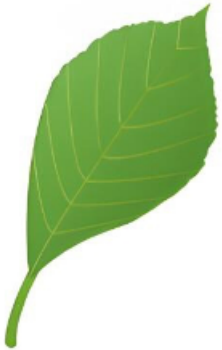

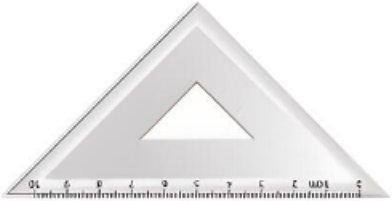

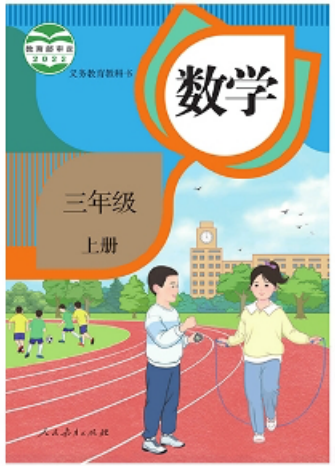

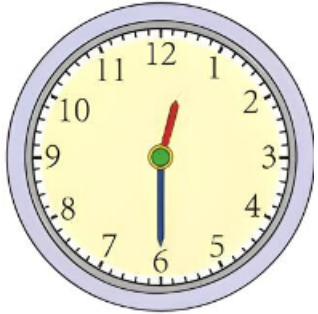

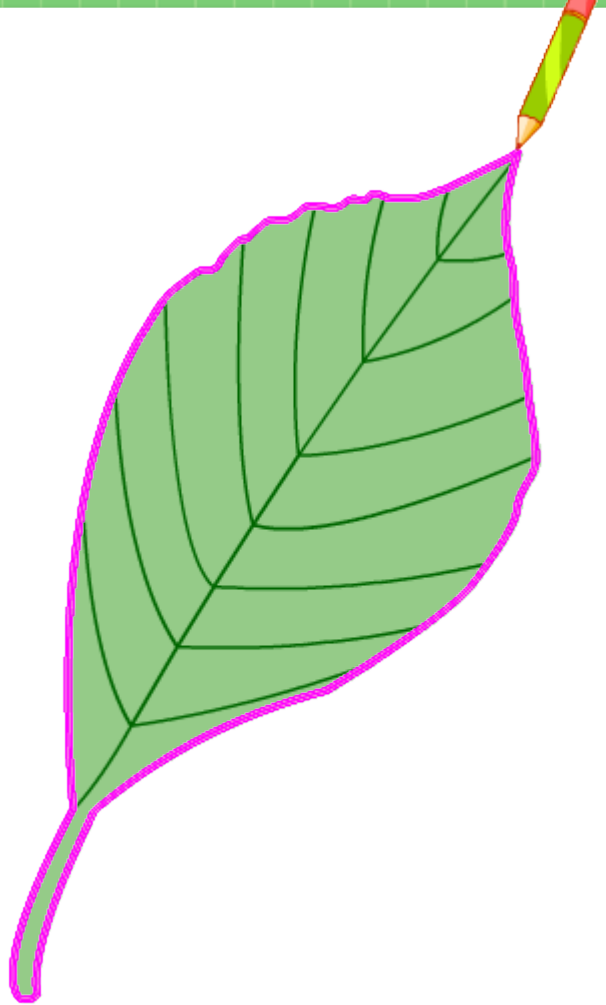

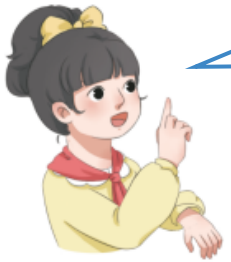

【课本P83页例3】

你能描出其他图形的一周吗？

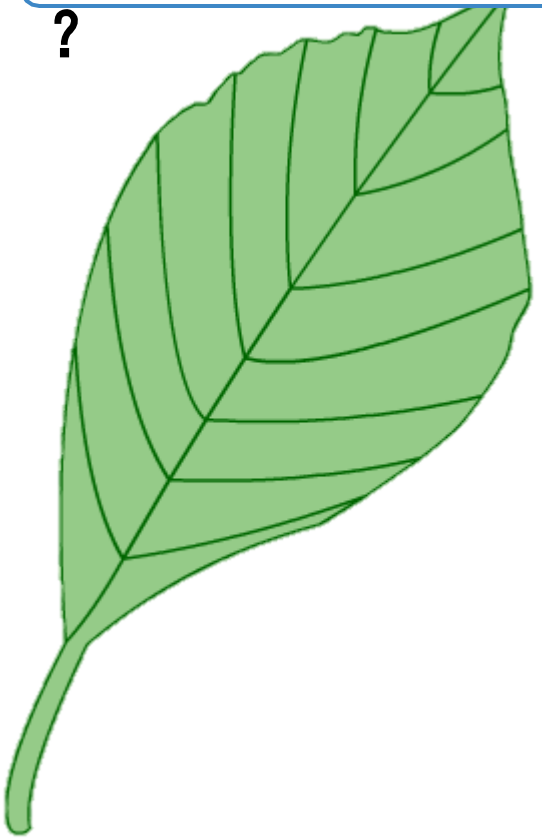

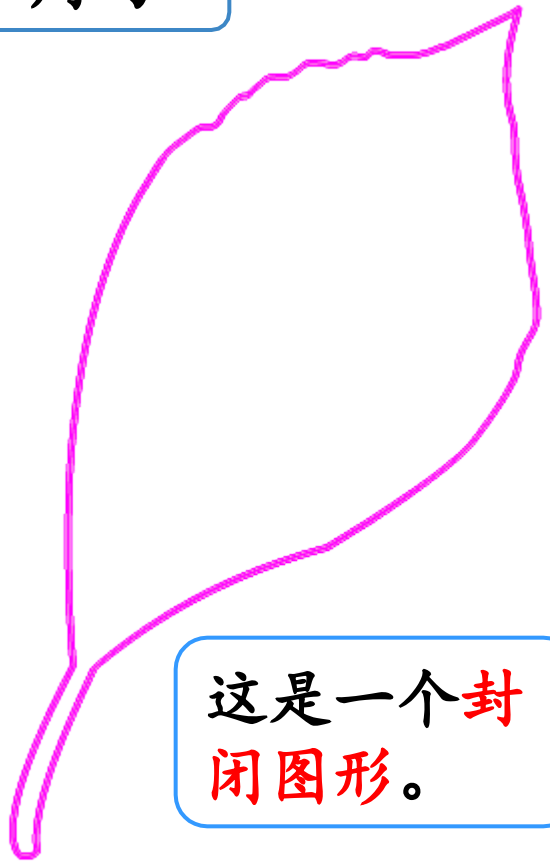

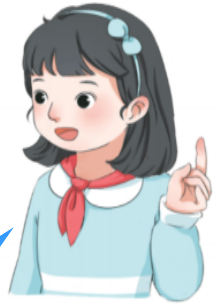

这是一个封闭图形。

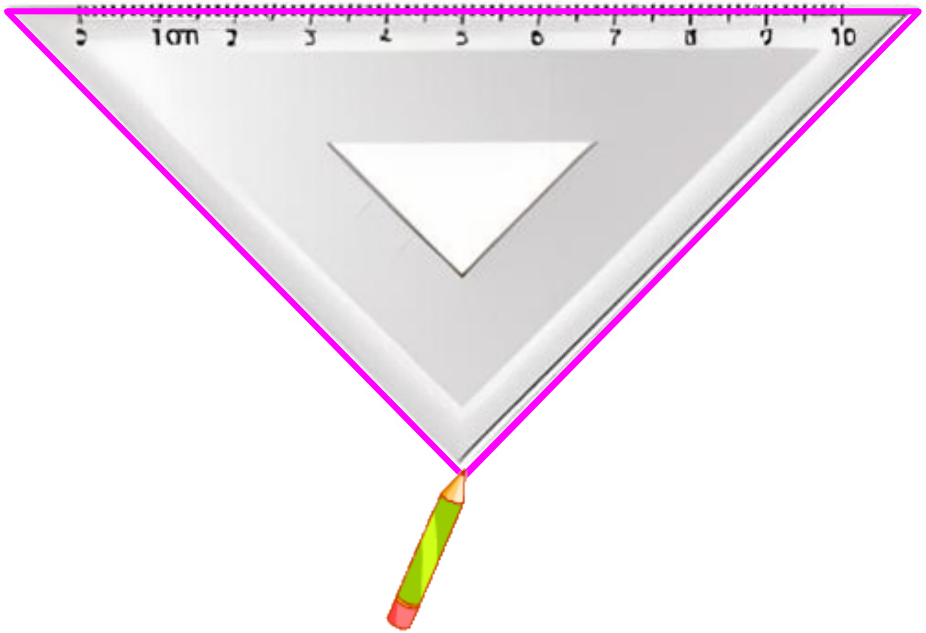
10
9
8
7
6
5
4
3
2
1cm

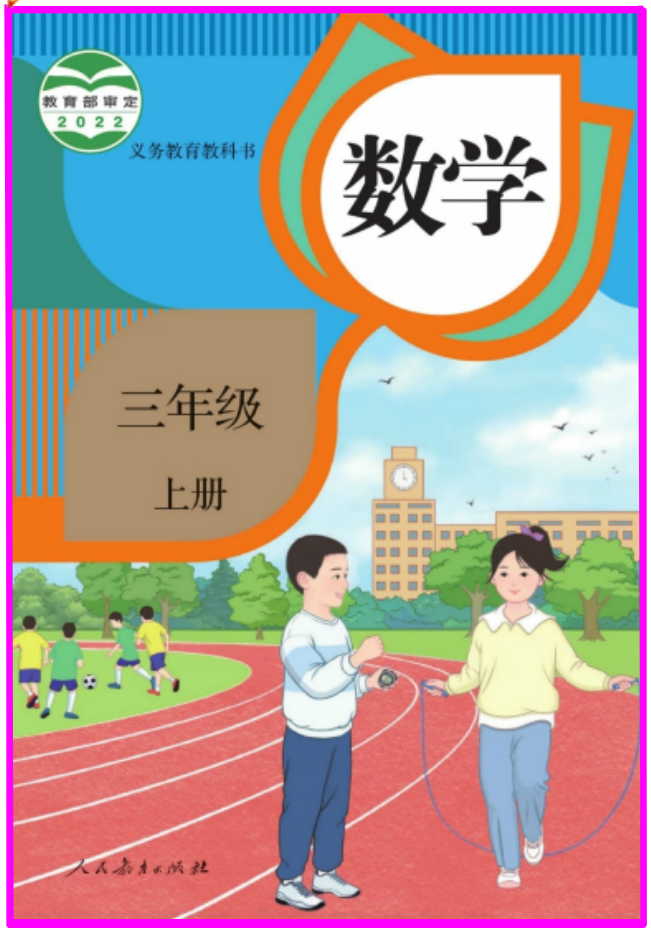
教育部审定
2022
义务教育教科书
数学
三年级
上册
人民教育出版社

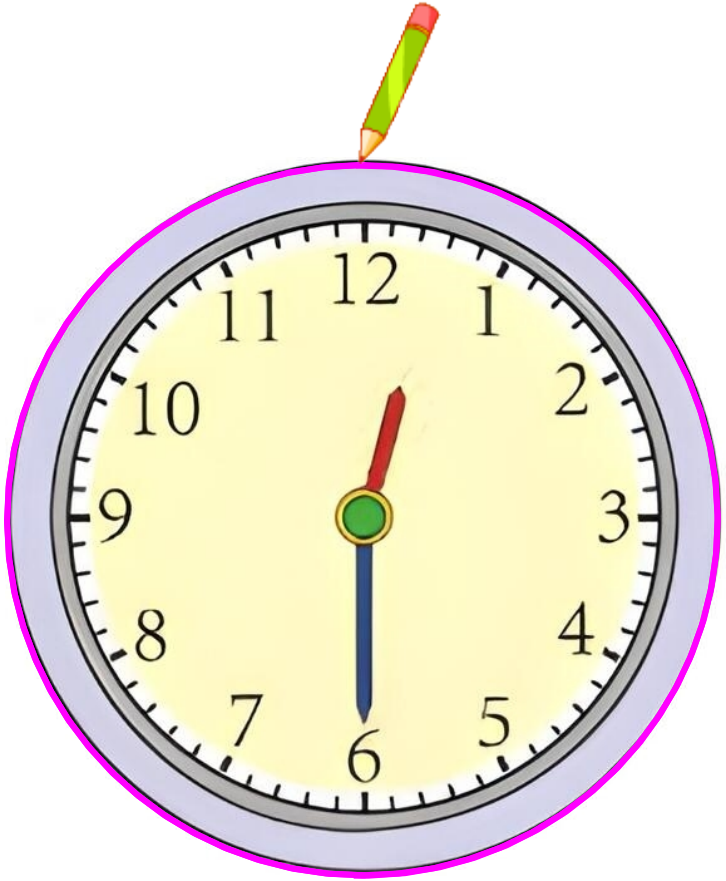
12
1
2
3
4
5
6
7
8
9
10
11

二、探究新知

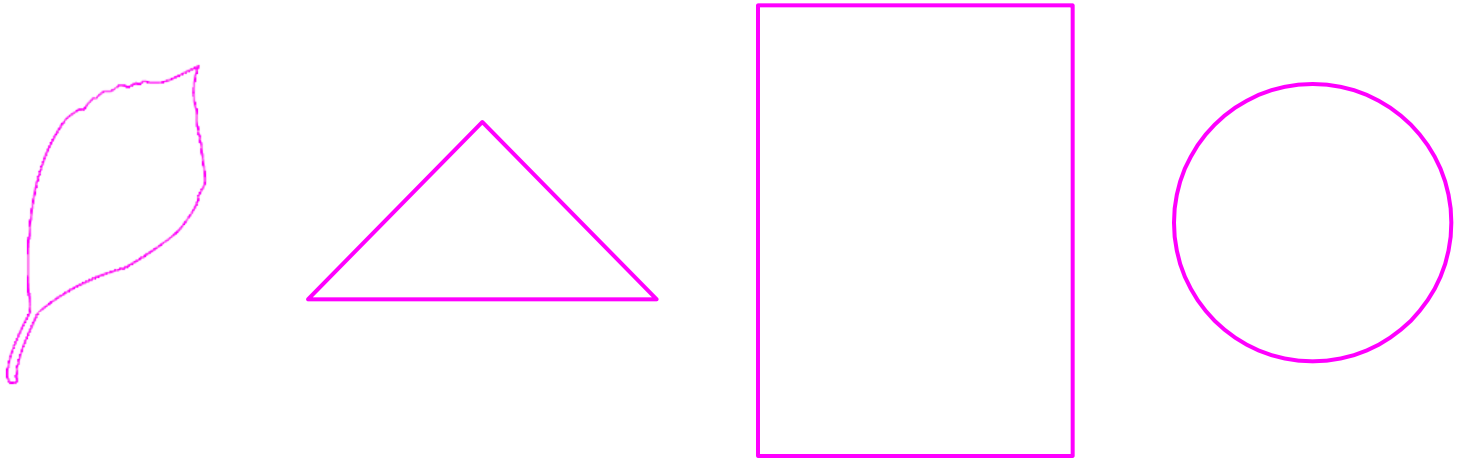

封闭图形一周的长度，是它的**周长**。

二、探究新知

辨一辨：下面的这几个图形有周长吗？

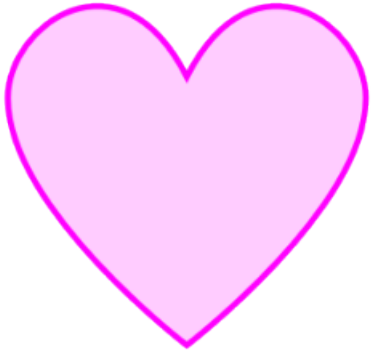

（√）

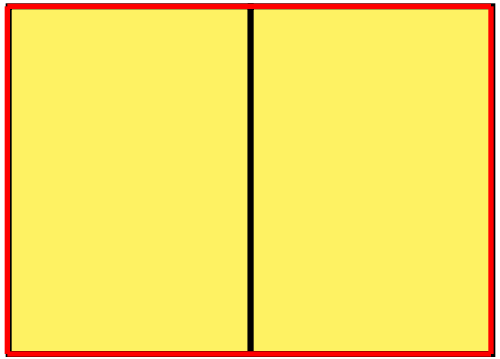

（√）

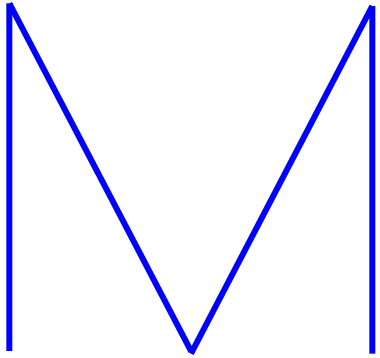

（×）

二、探究新知

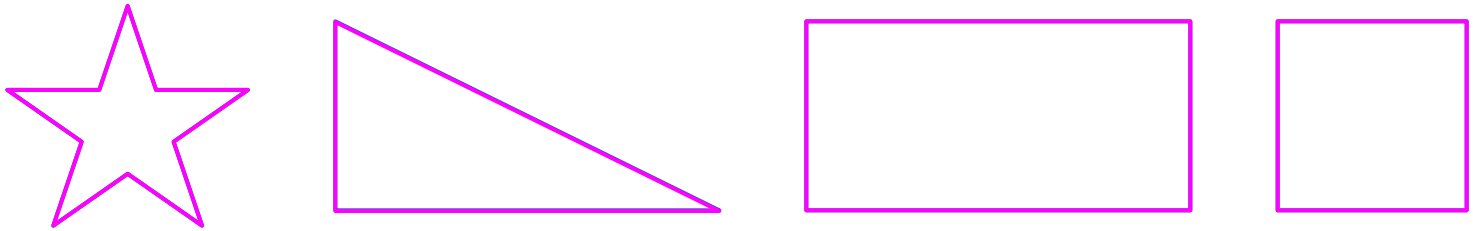

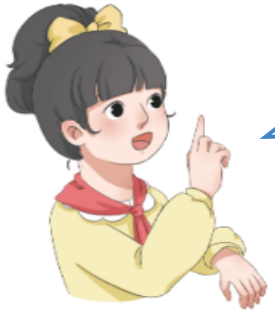

3 【课本P83页例3】

结合周长的概念用彩笔描出上面图形的周长吧！

二、探究新知

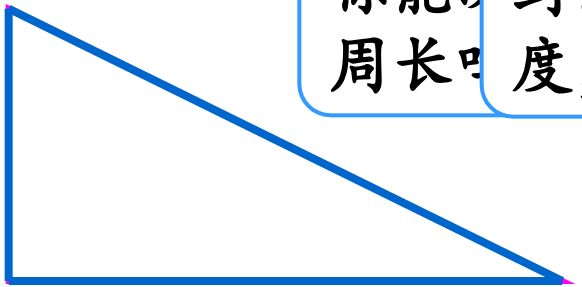

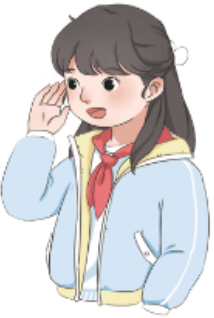

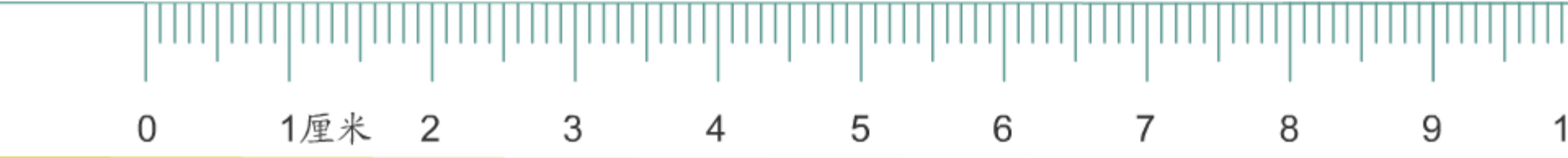

你能测 封闭图形一周的长
周长吗 度，是它的周长。

以上内容仅为本文档的试下载部分，为可阅读页数的一半内容。如要下载或阅读全文，请访问：https://d.book118.com/305223210313012004