巧算24点

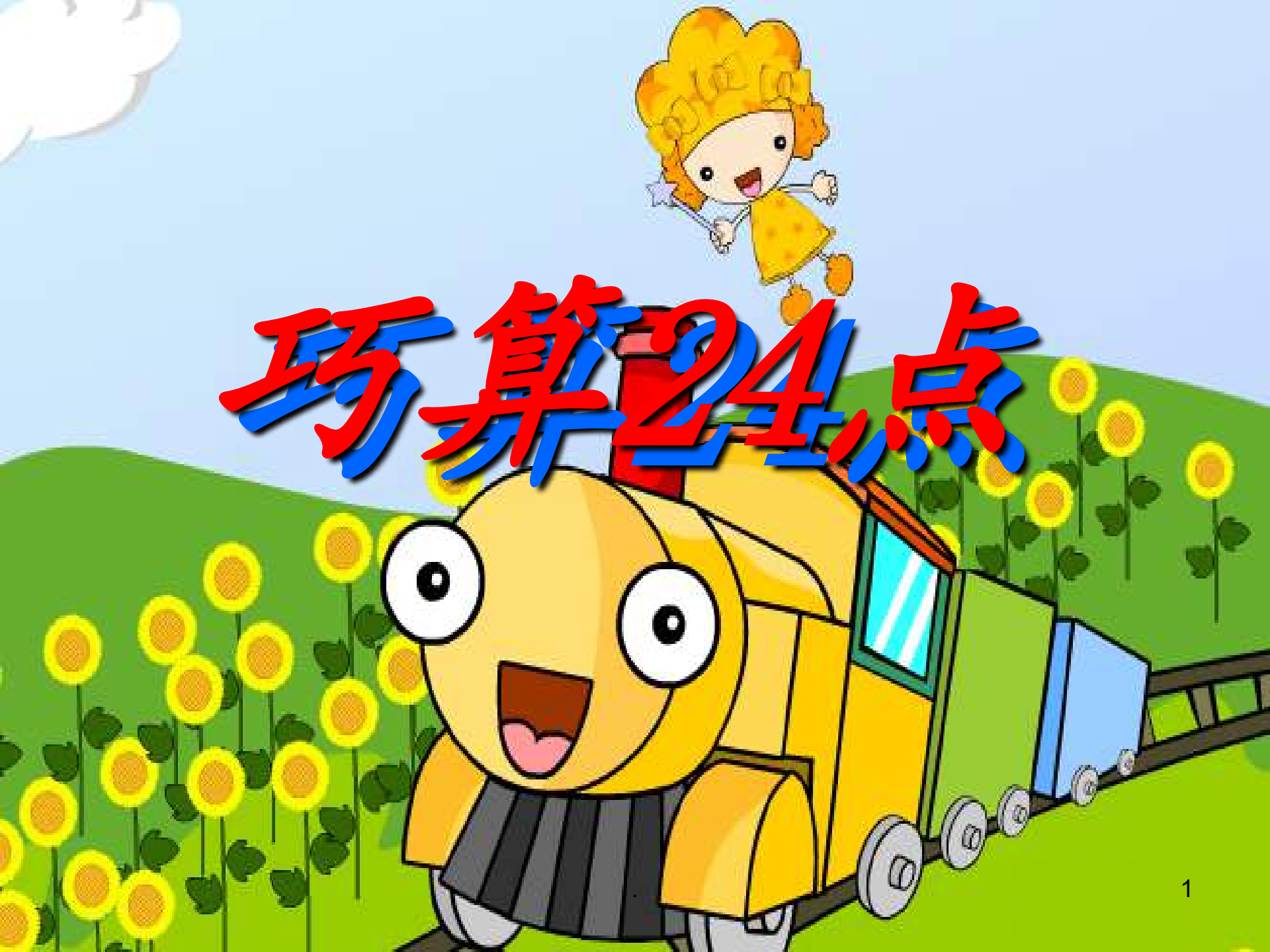

巧算“24点”比赛要求

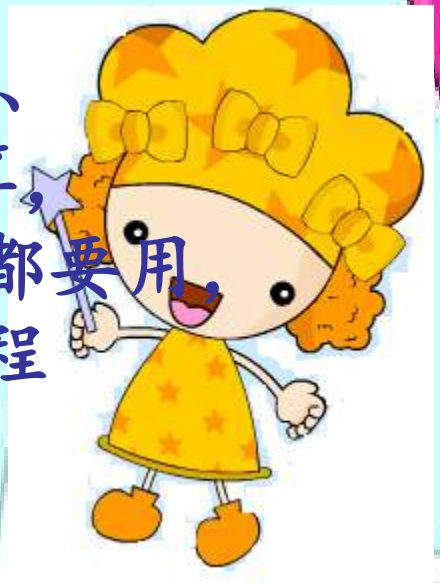

用4张数字牌，运用“＋、－、×、÷”的方法进行计算，使其结果等于24，每张牌都要用，并且只能用一次，运算过程中可以使用括号。

巧算24点决赛

班级 ____姓名 ____

(5) 6 6 4 2

6×2 = 12

12−6 = 6

6×4 = 24

或4×(6×2−6)

准备好了吗？现在开始！

（每题30秒）

写上姓名别忘了

第1题

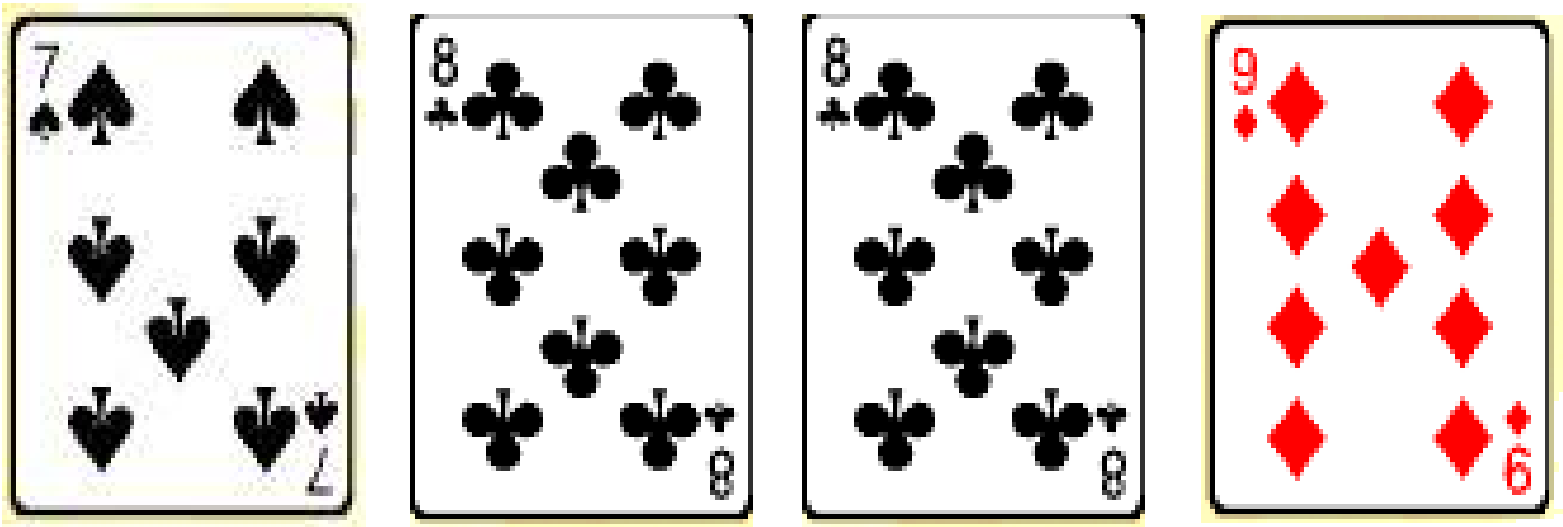

第2题

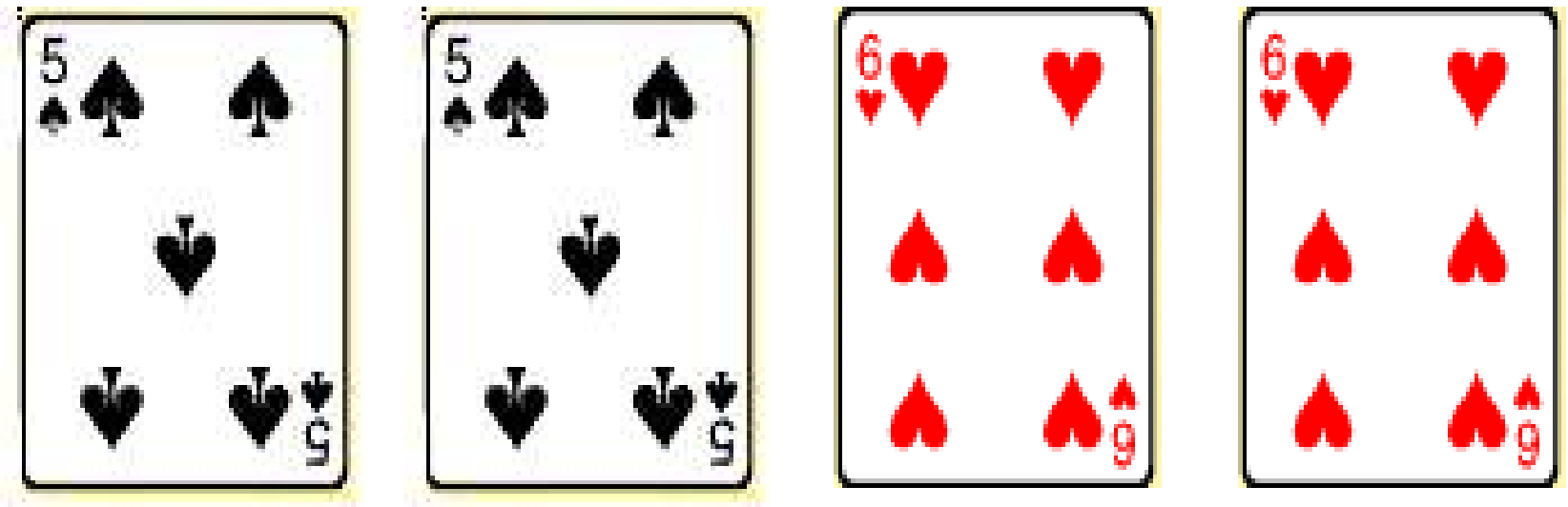

第3题

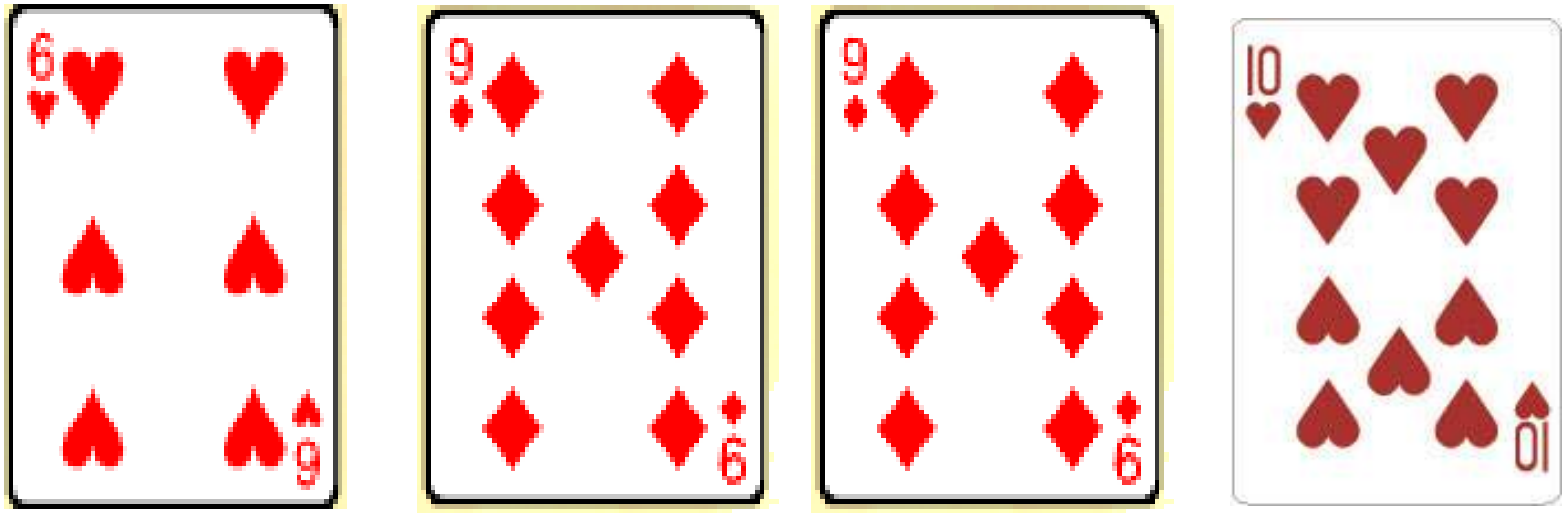

第4题

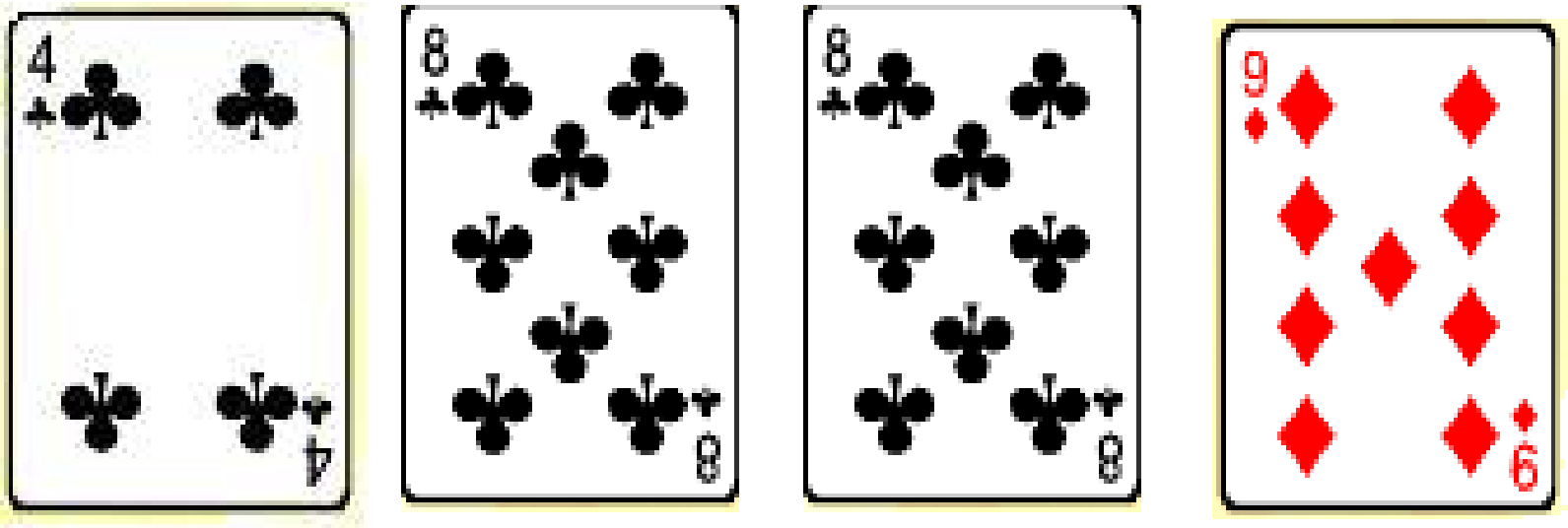

第5题

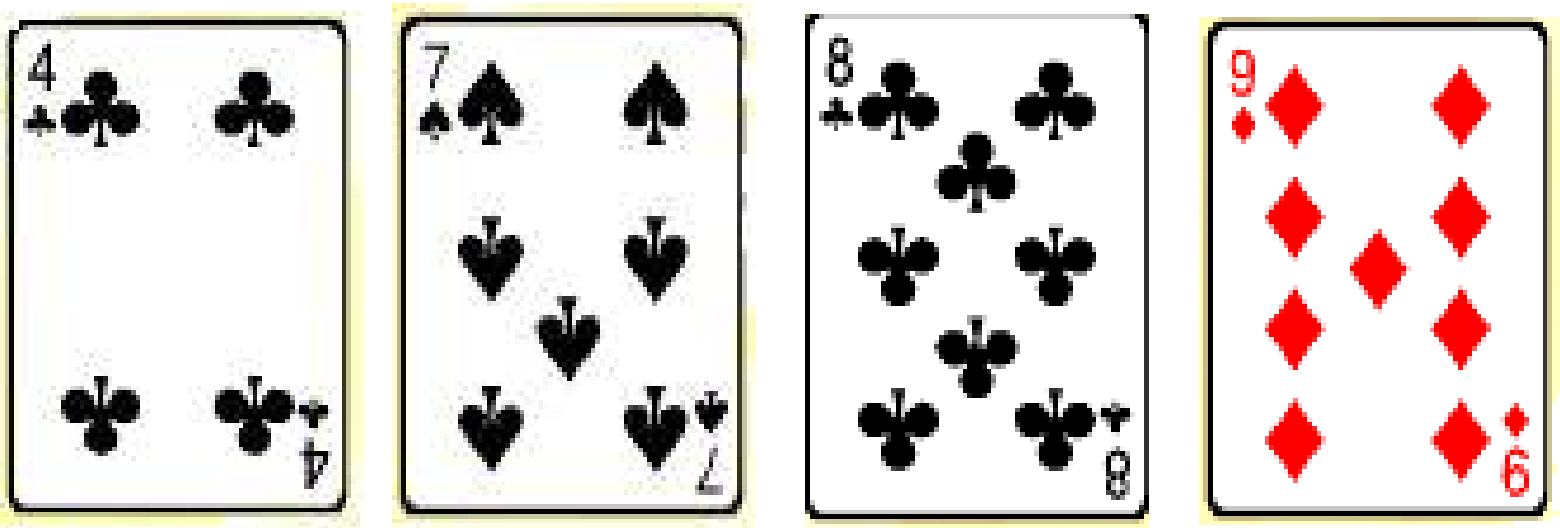

第6题

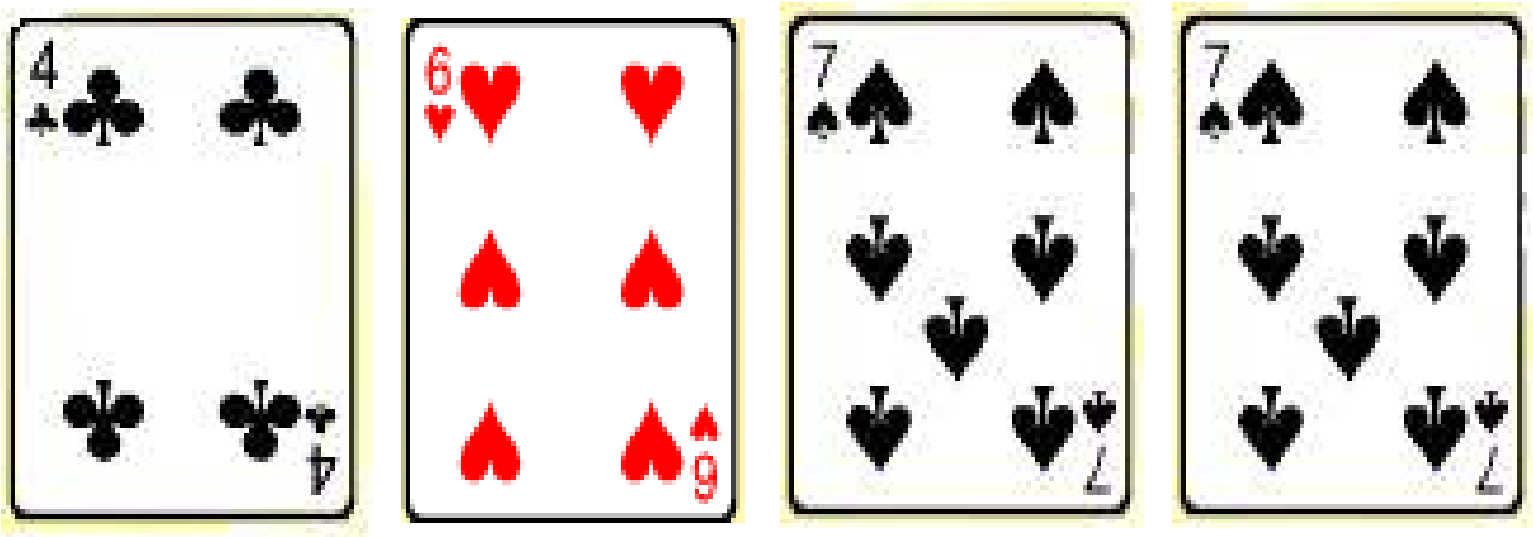

第7题

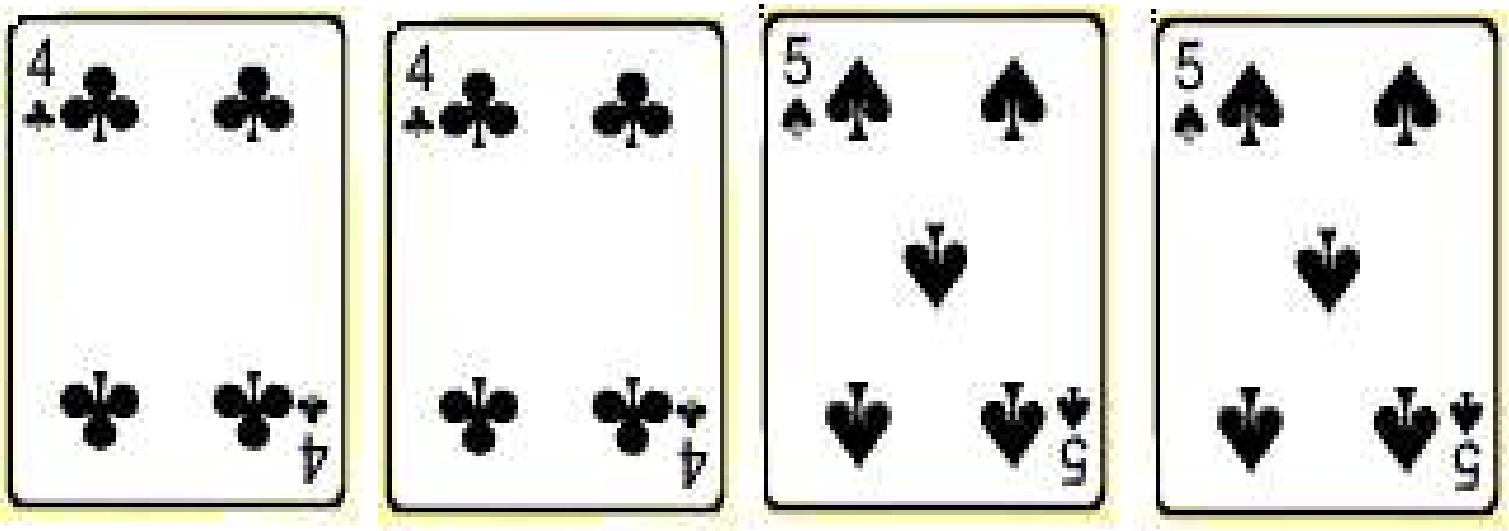

第8题

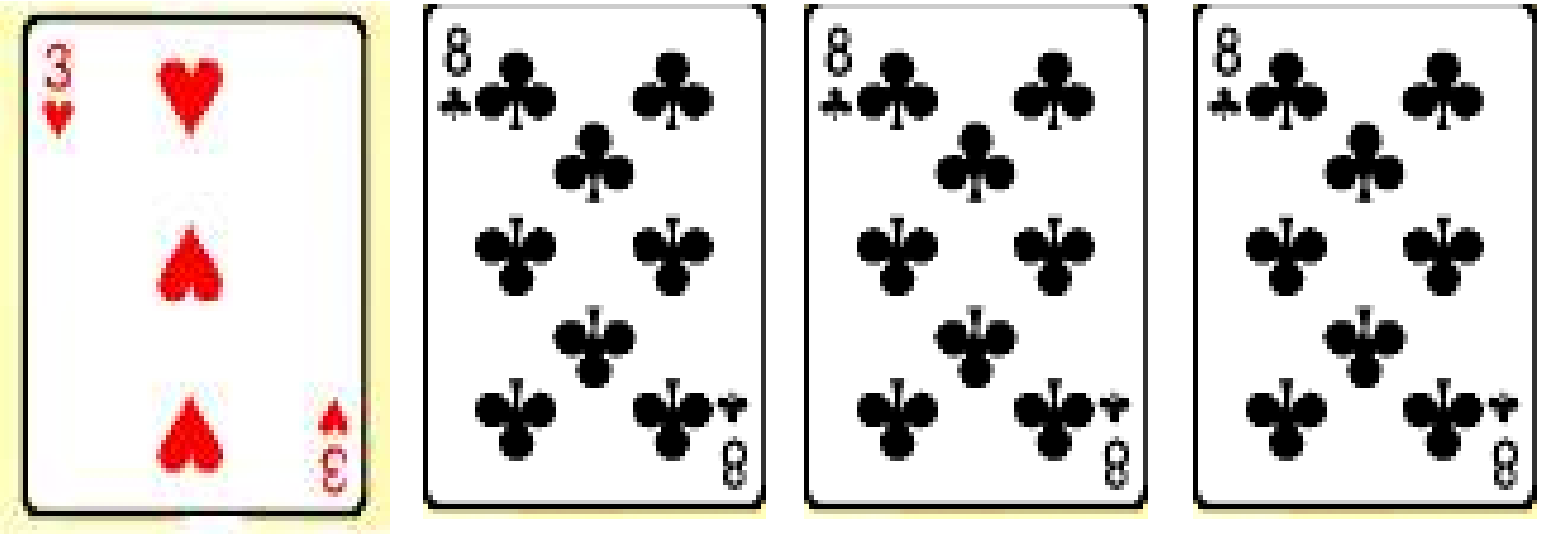

第9题

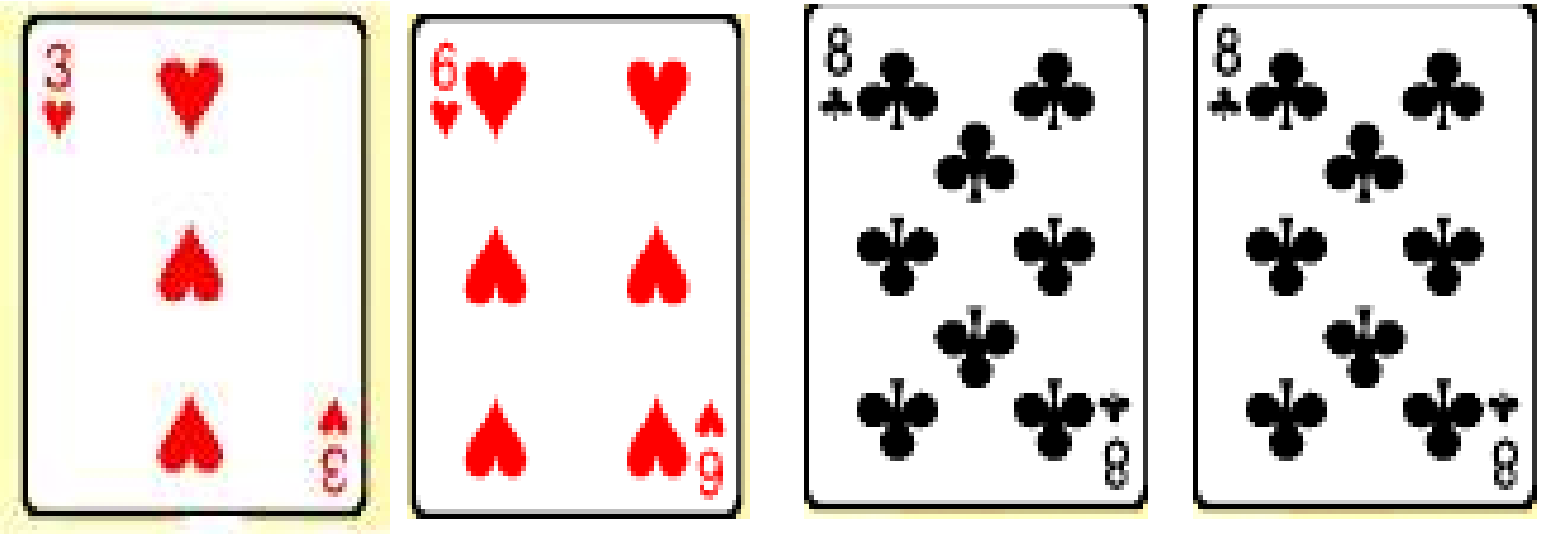

第10题

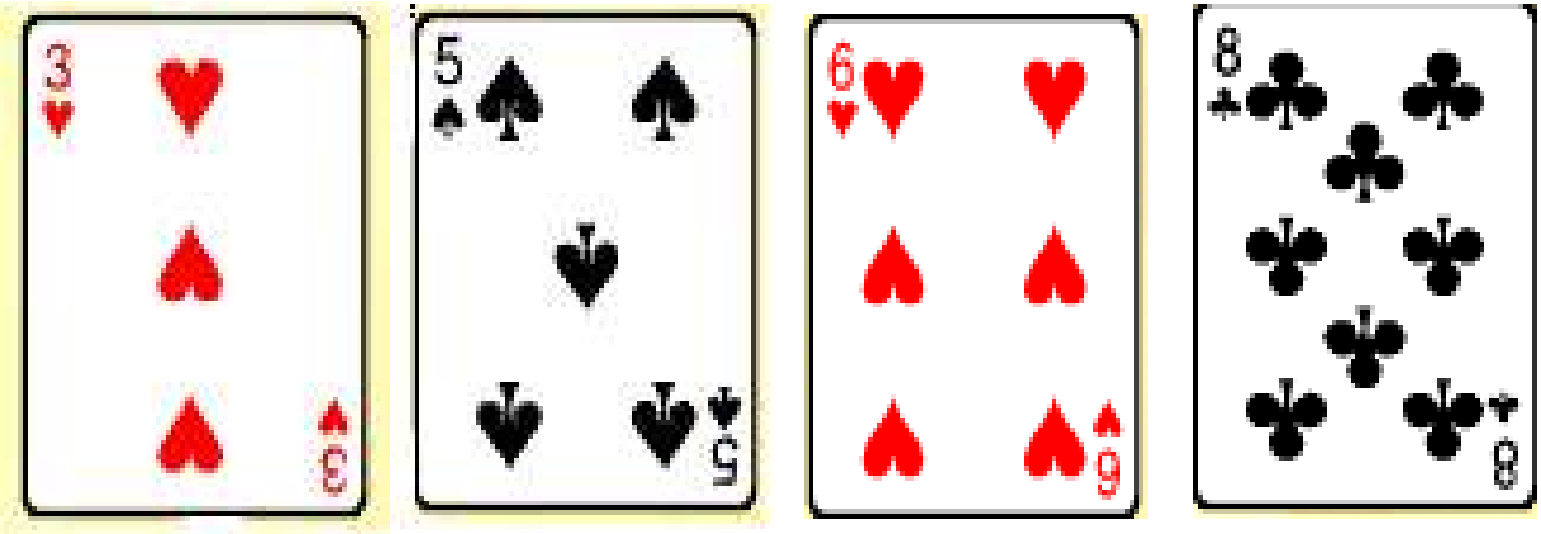

第11題

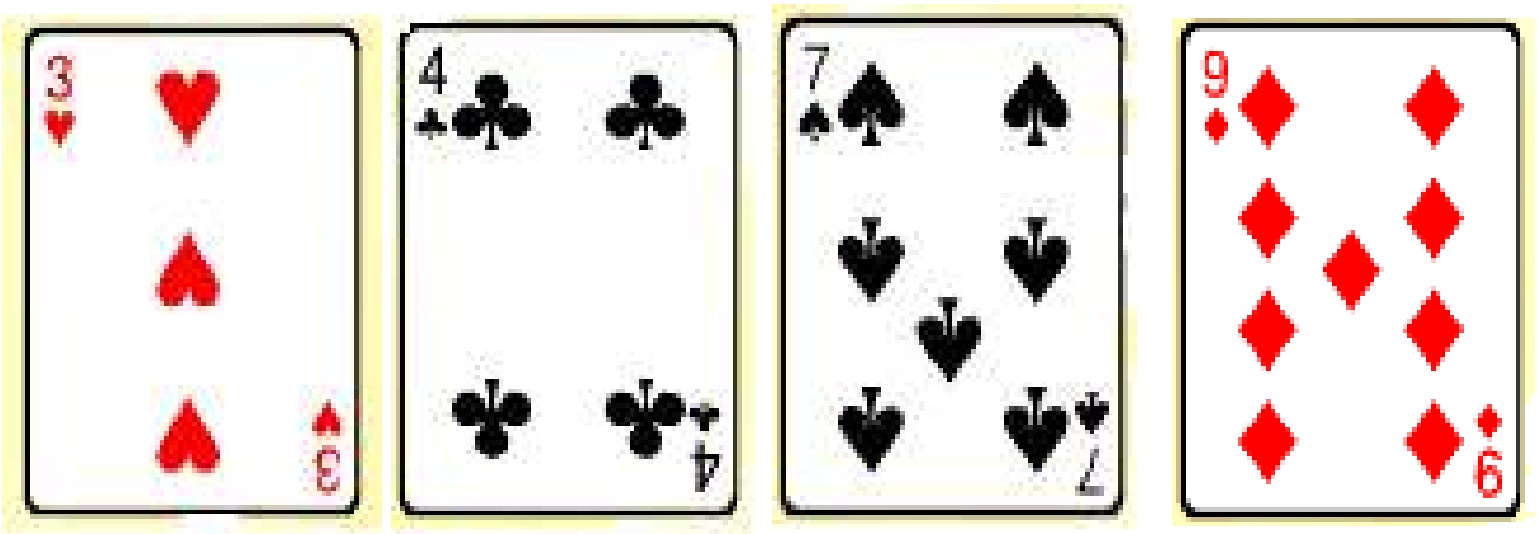

第12题

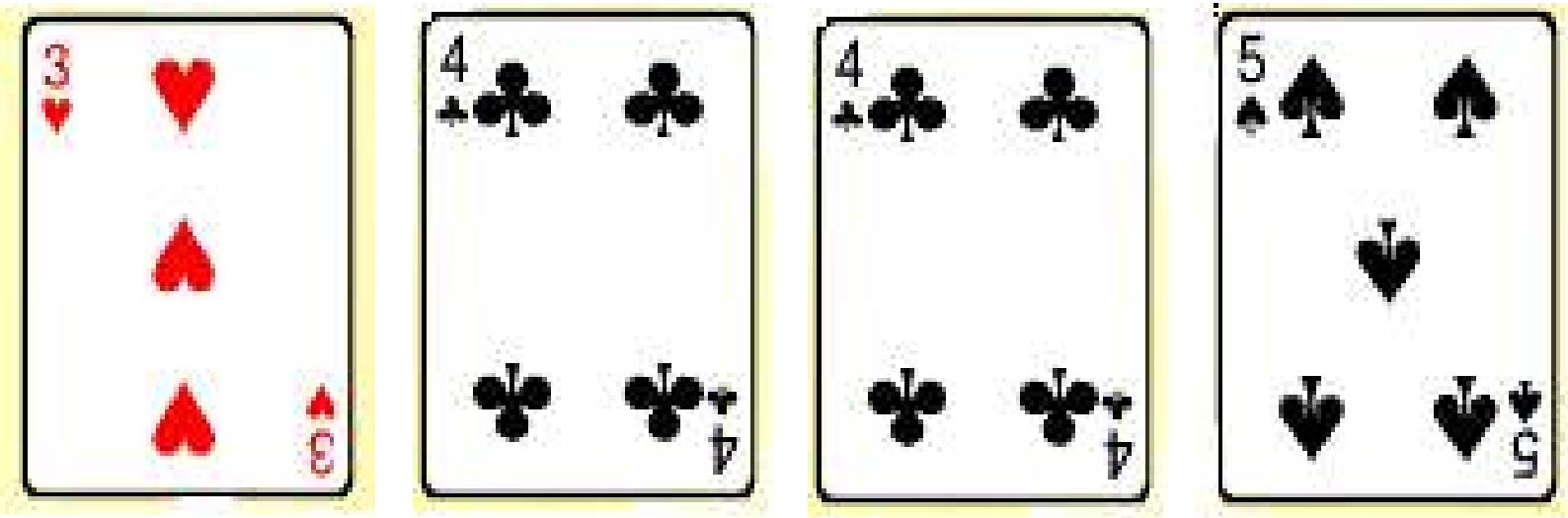

第13题

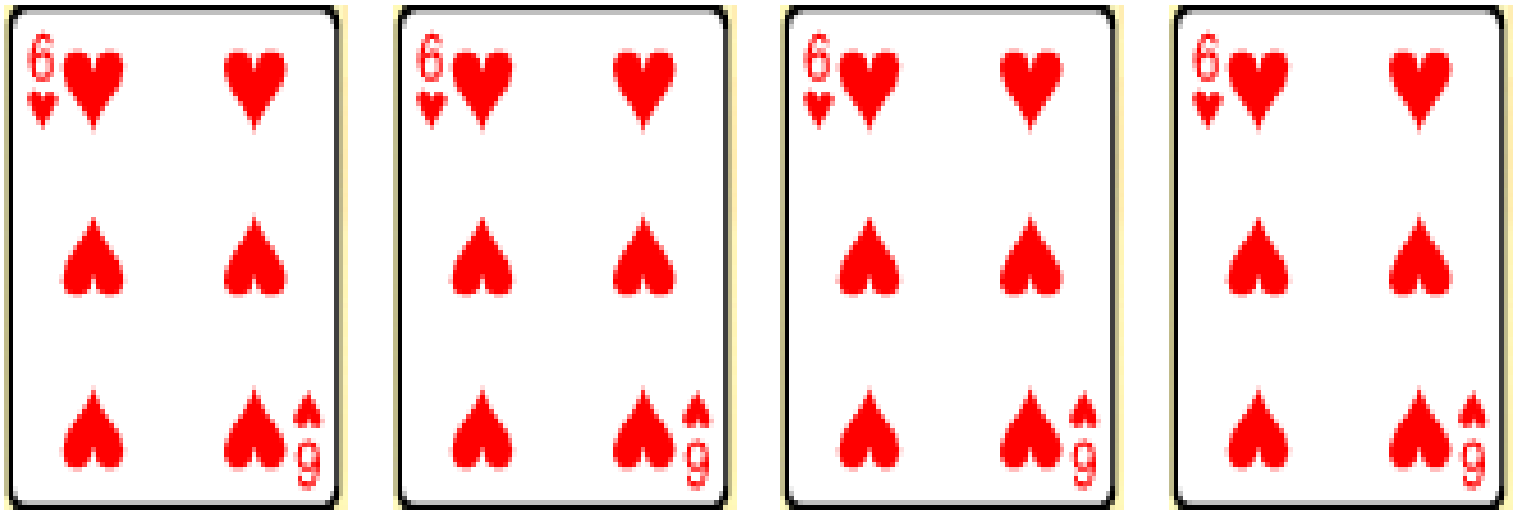

第14题

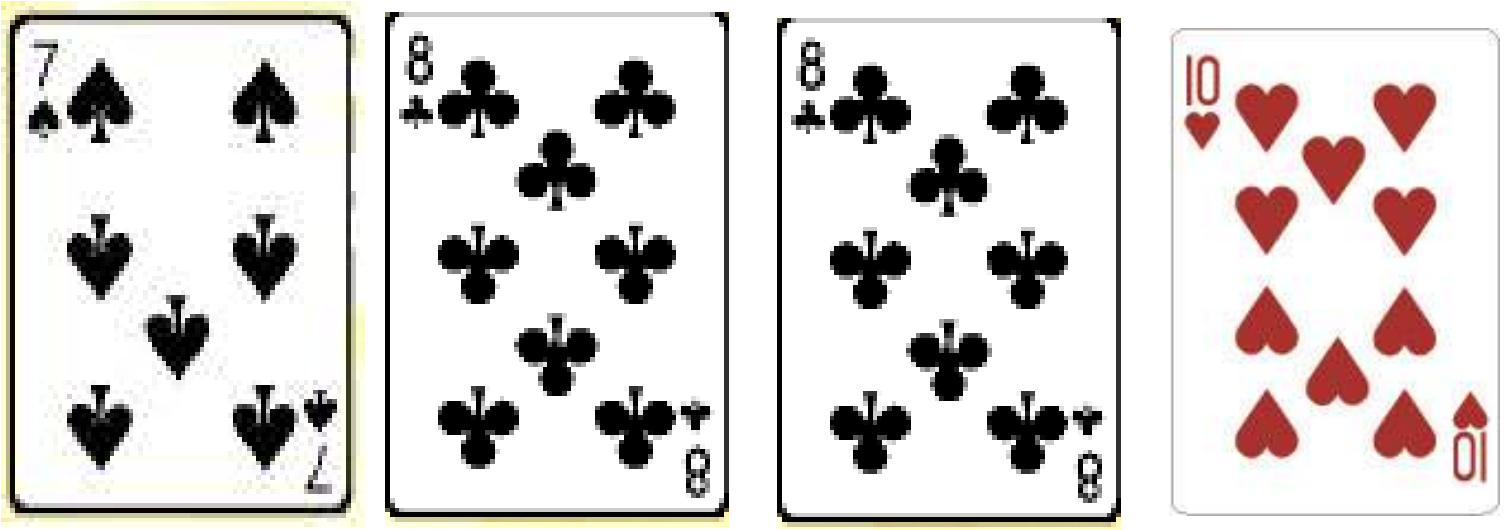

第15题

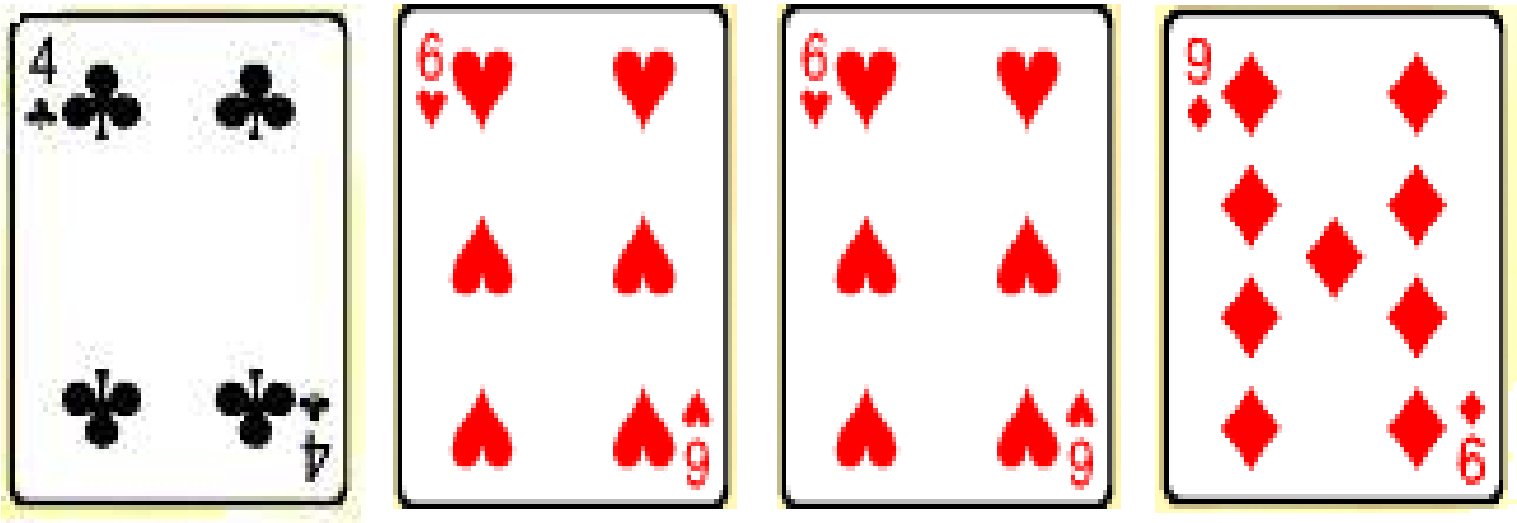

第16题

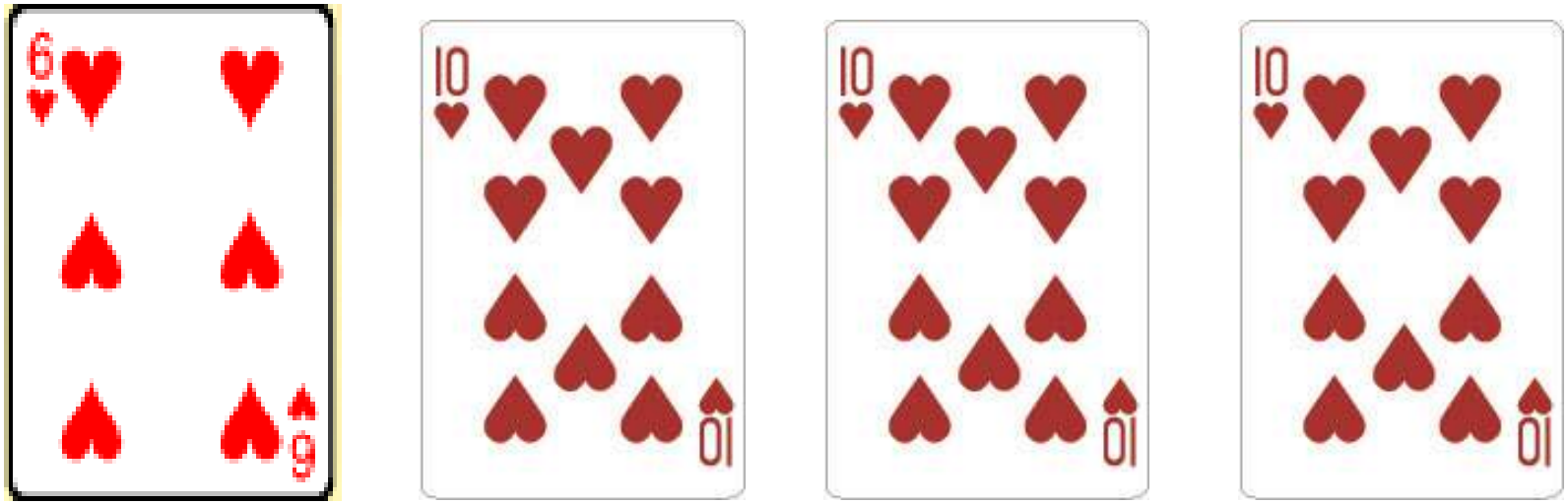

第17题

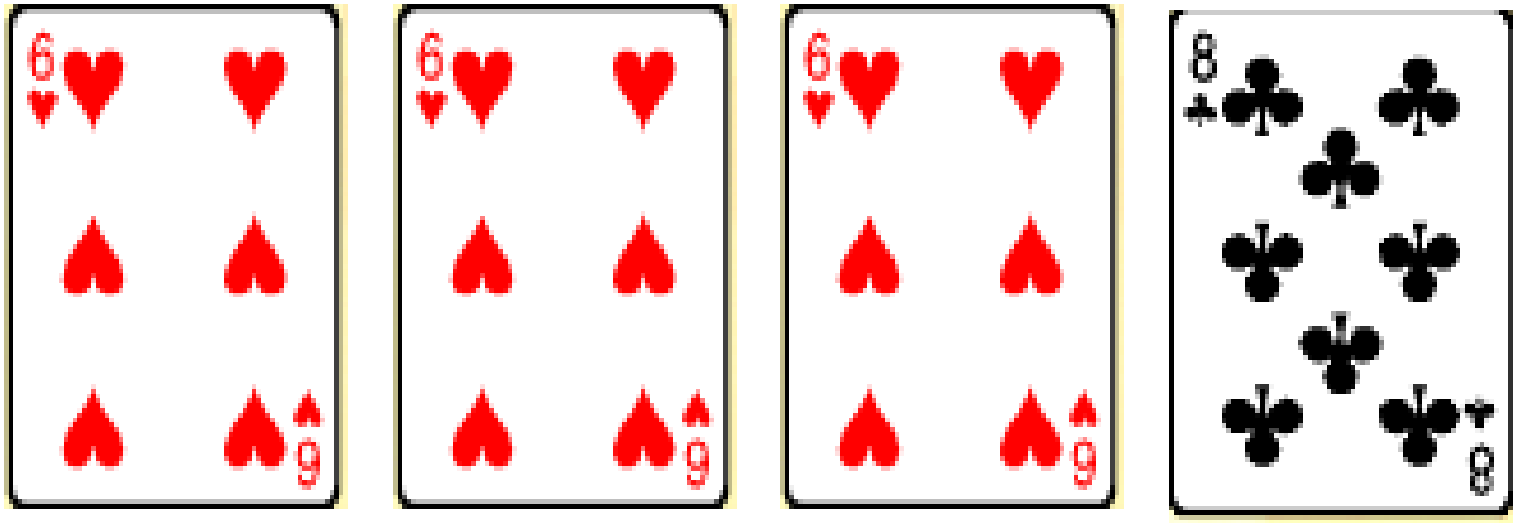

第18题

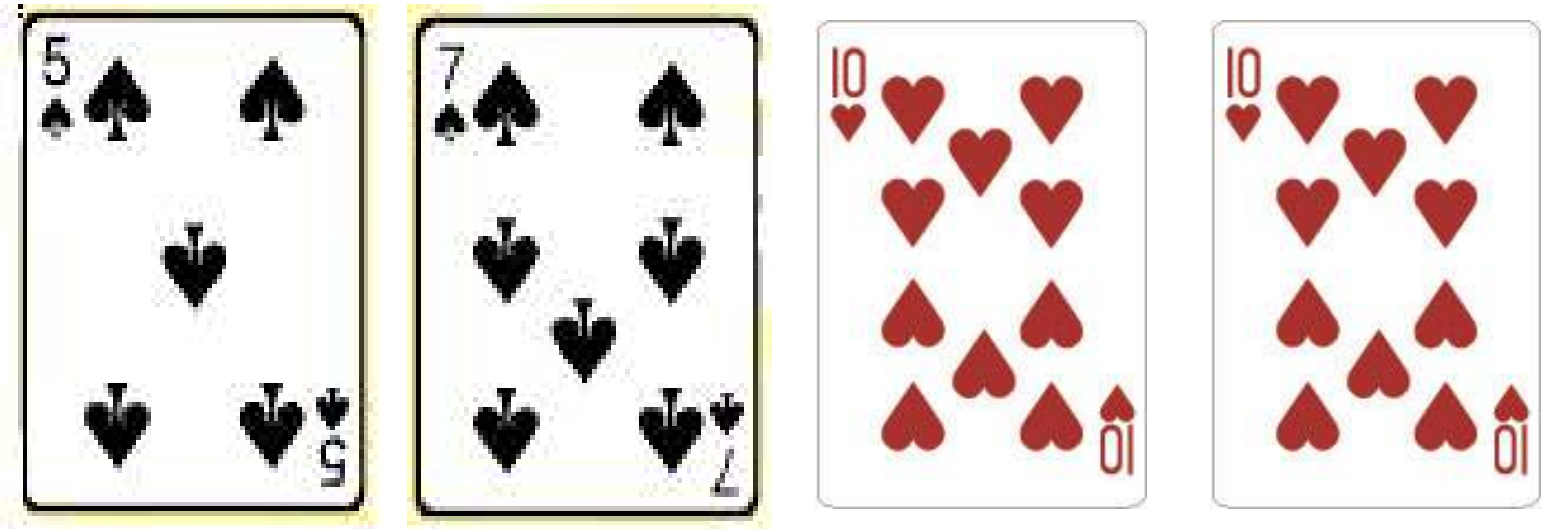

第19题

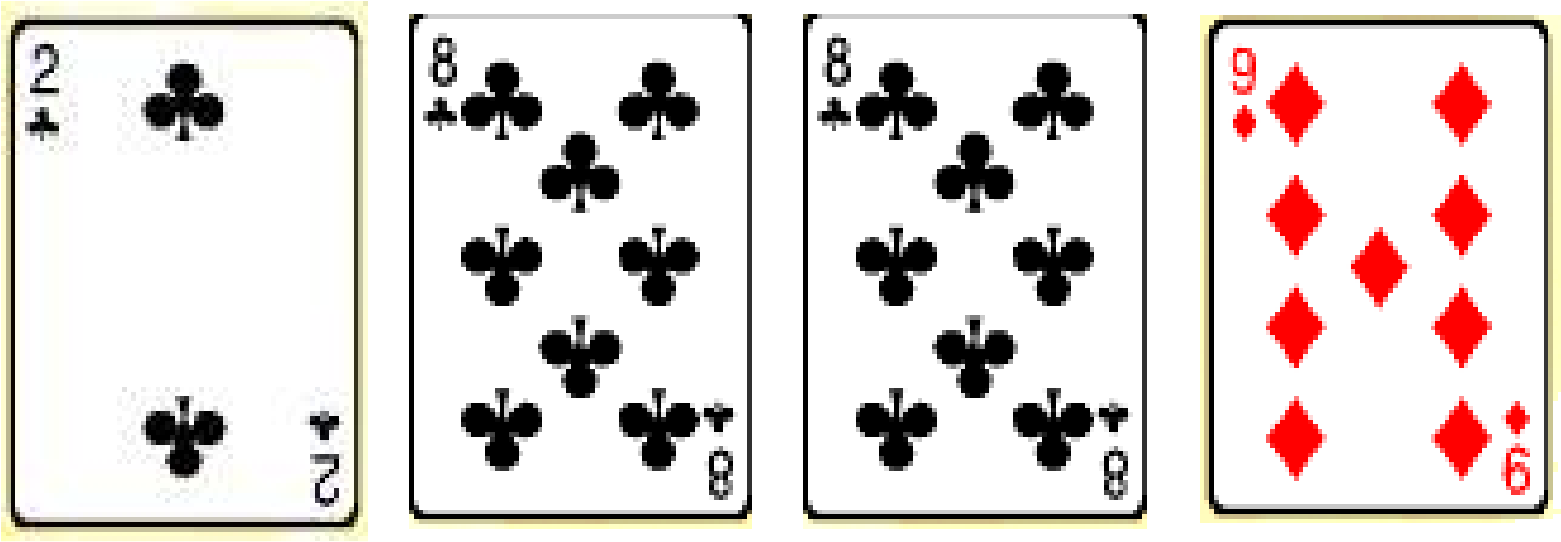

第20题

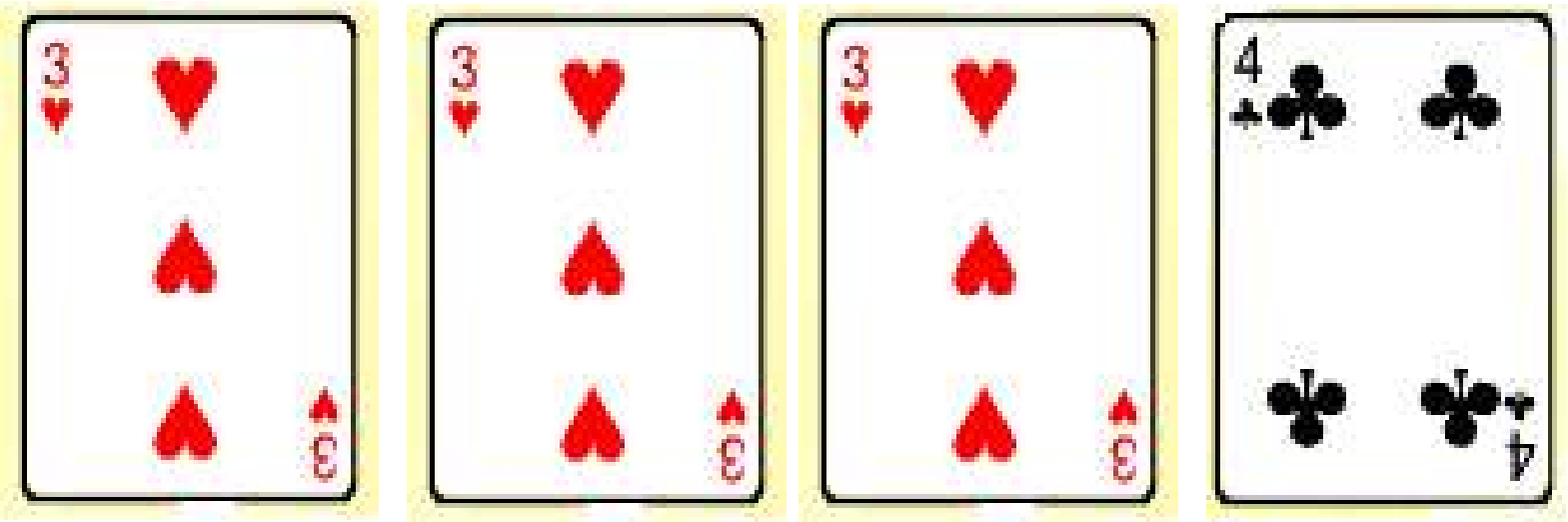

第21題

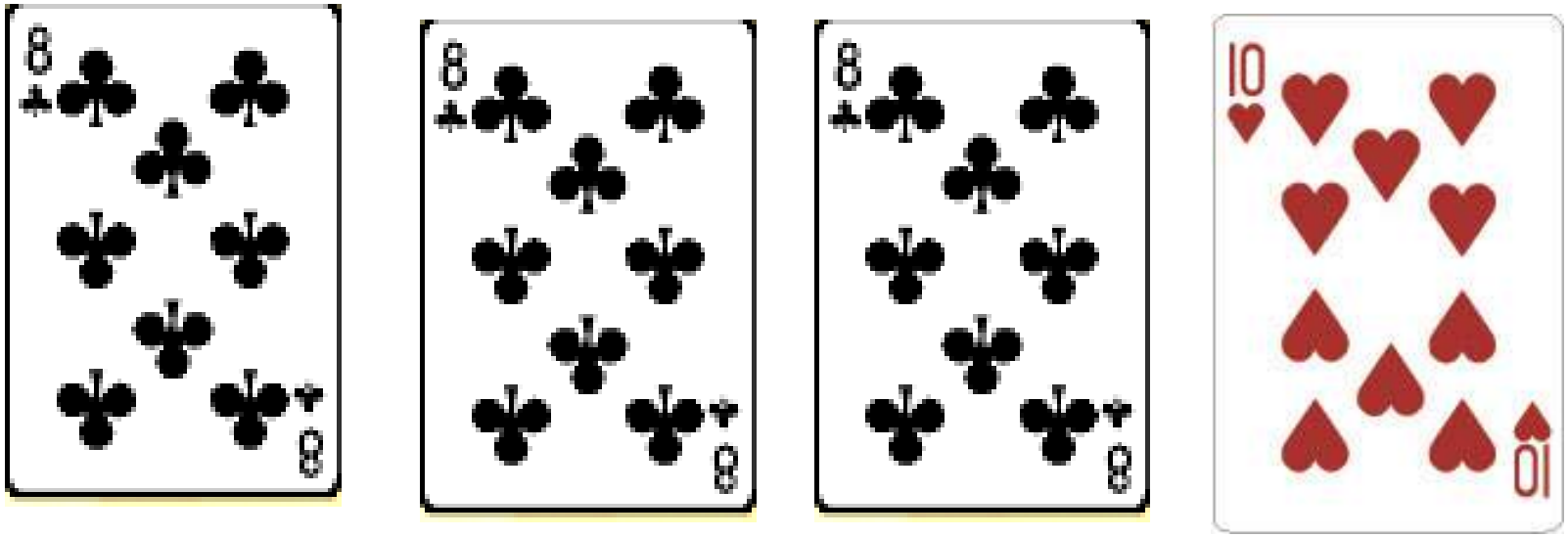

第22题

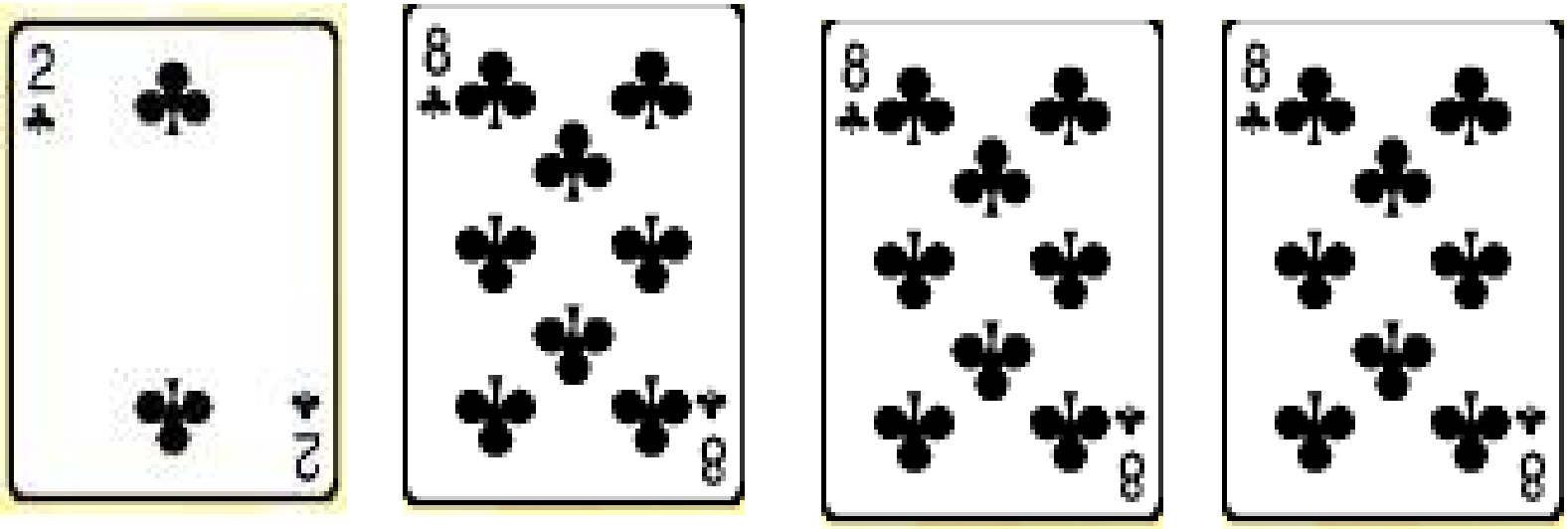

第23題

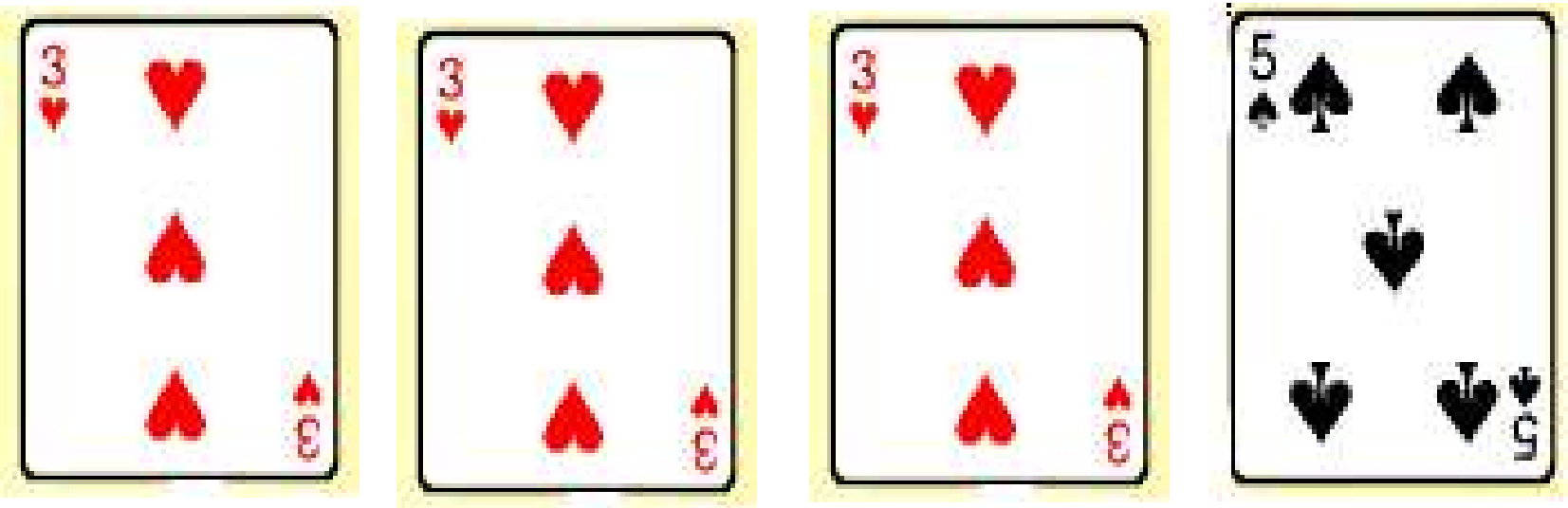

以上内容仅为本文档的试下载部分，为可阅读页数的一半内容。如要下载或阅读全文，请访问：https://d.book118.com/336200242240010155