沪教版一年级数学下册

线　段

学习目标：

1. 使同学们认识线段并能熟练辨认线段。

2. 能够熟练正确地解决有关题目。

走哪条路呢？

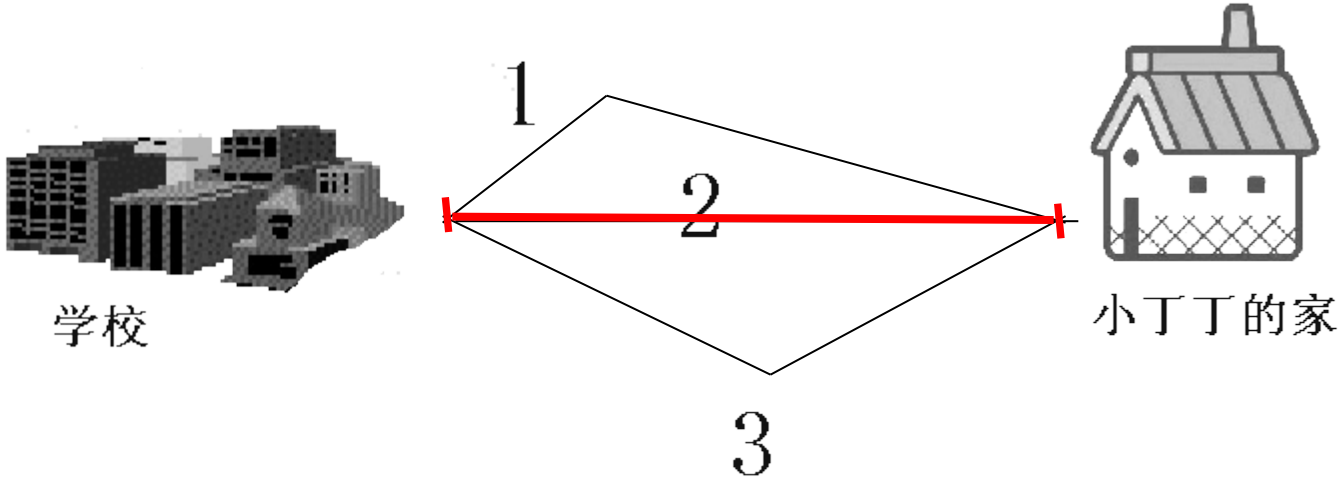

请仔细观察

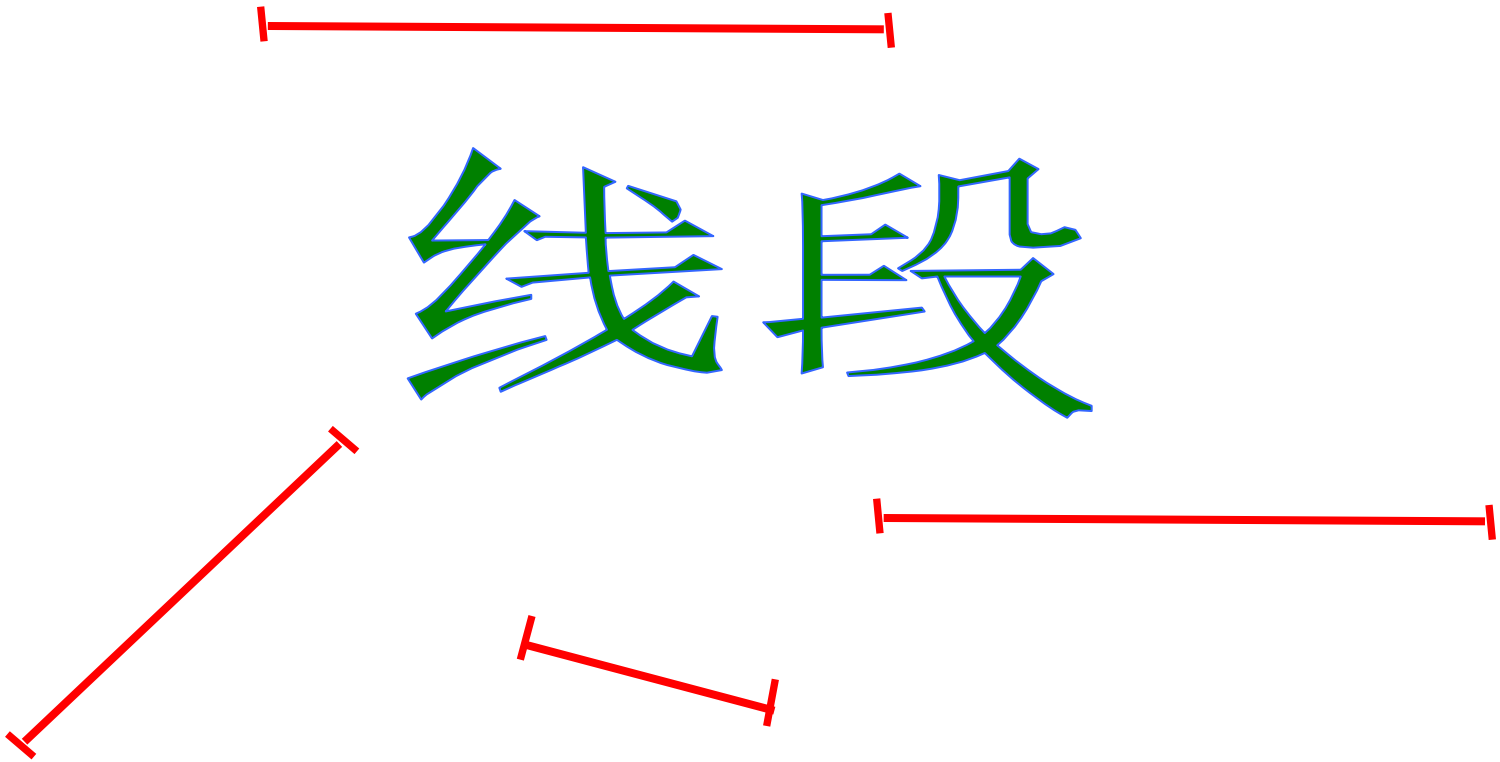

判断：是线段吗？

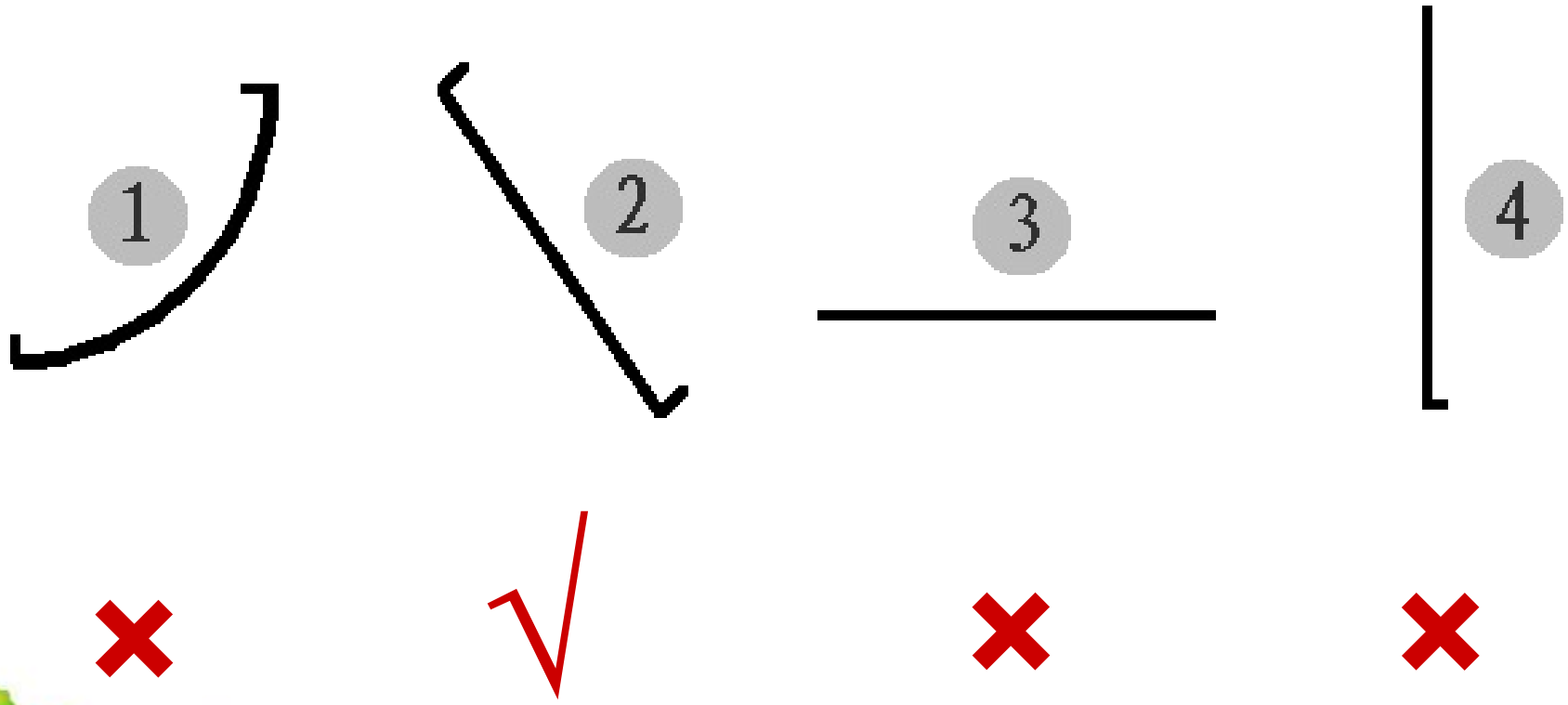

下面哪些是线段？

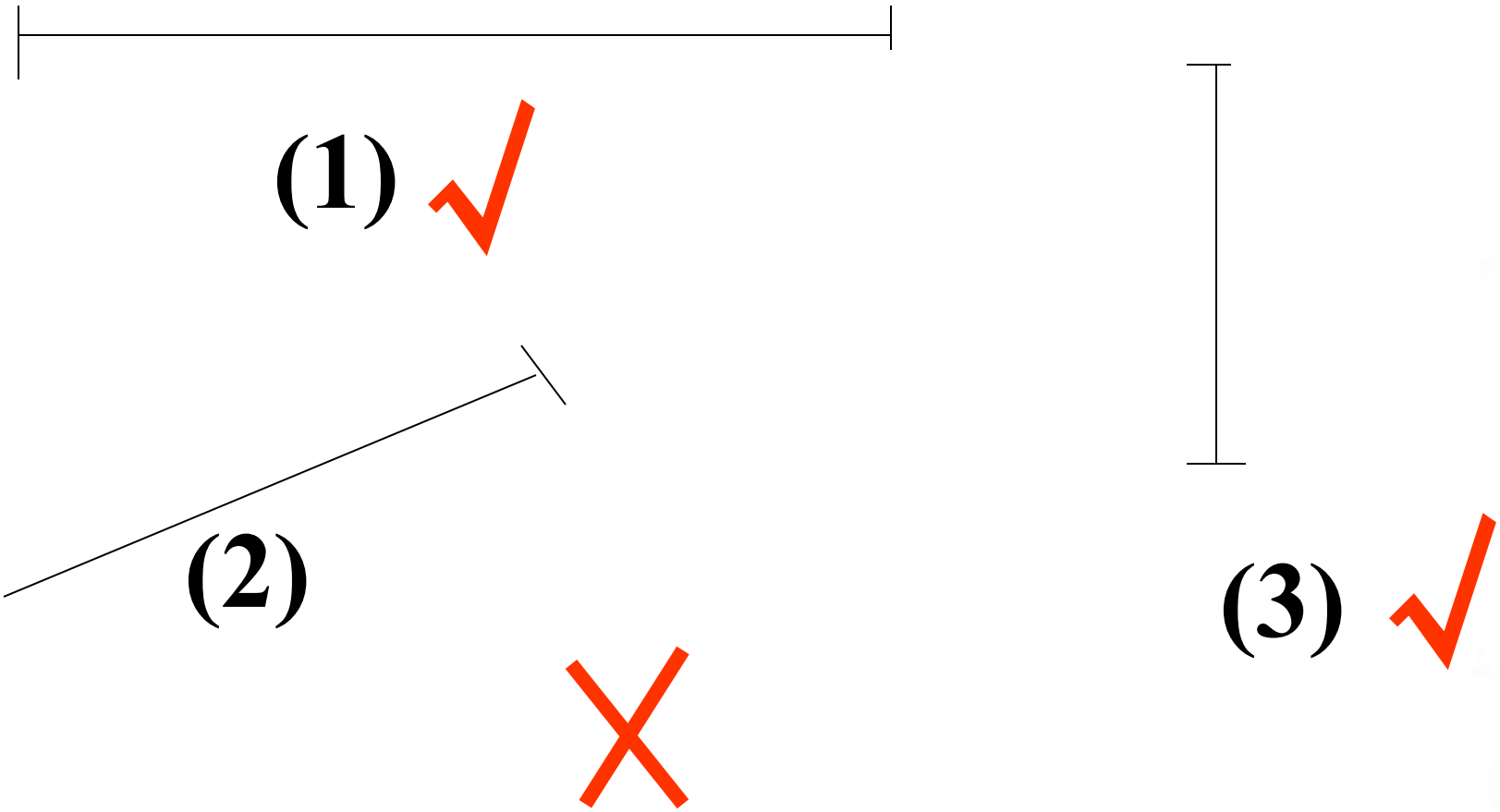

下面哪些是线段？

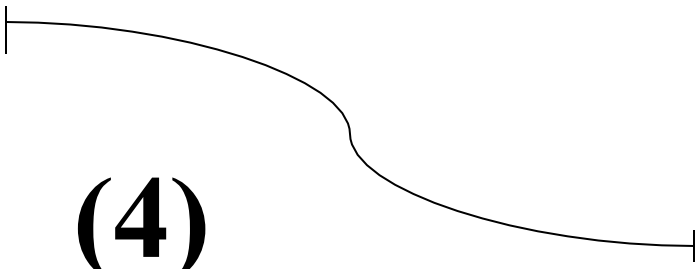

(4) ✗

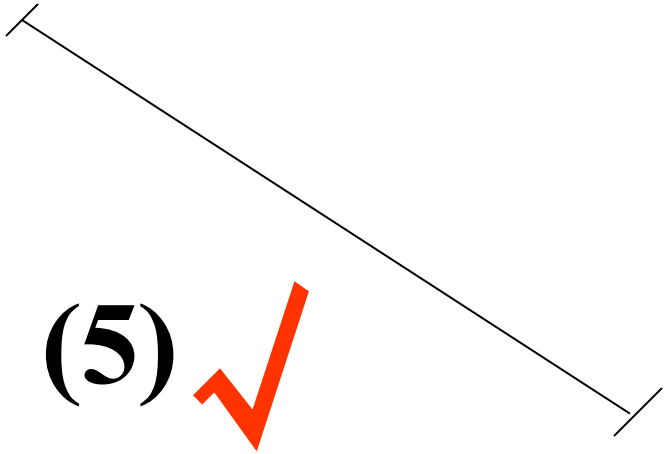

(5) ✓

(6) ✗

量一量

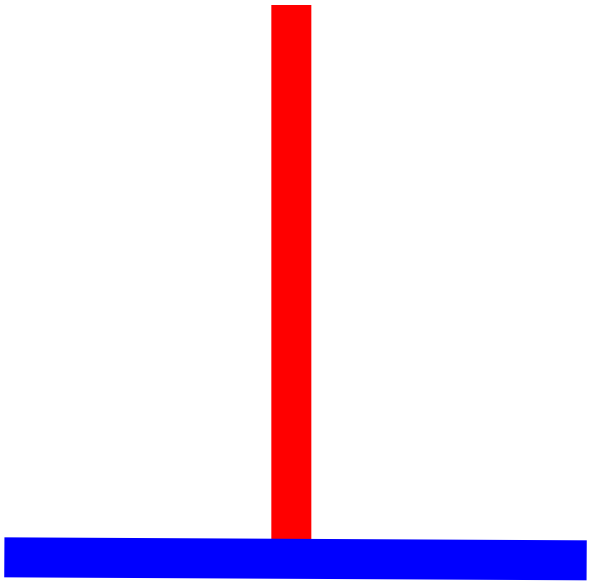

量一量

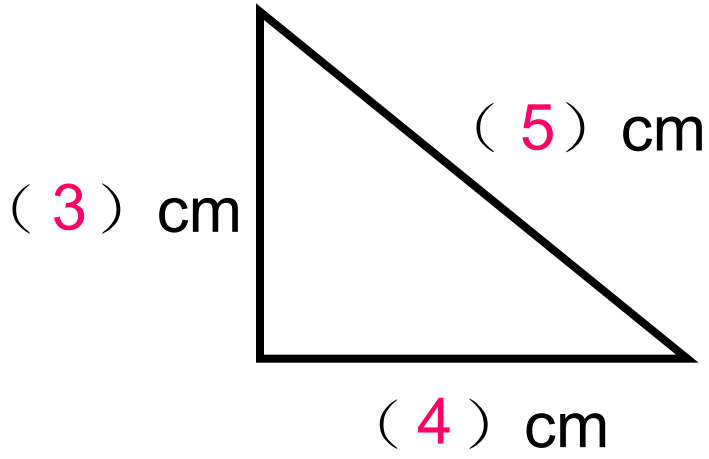

画一条线段。

1　　2　　3

1.

2.

3.

画一条长4厘米的线段。

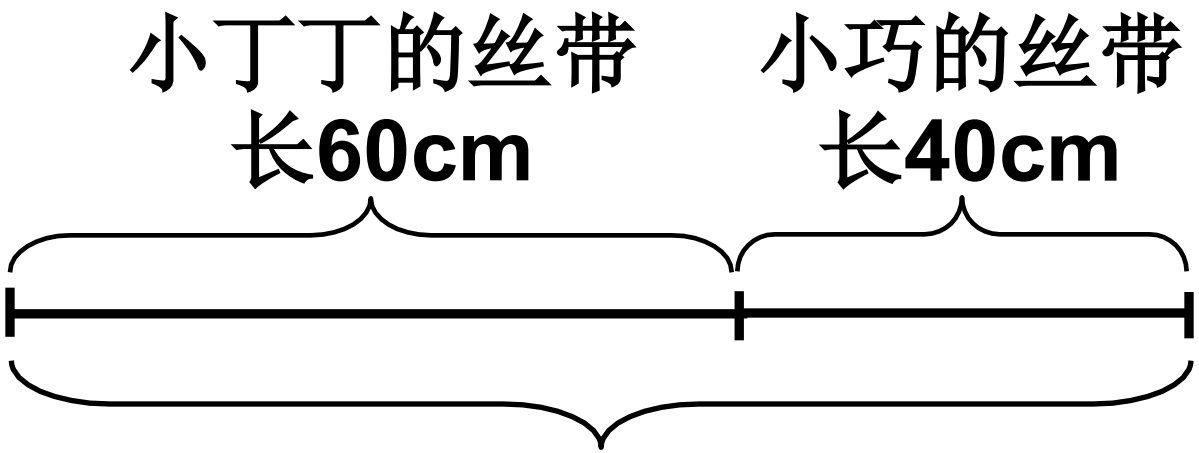

母亲节要来了，小丁丁和小巧都为妈妈准备了礼物，他们到礼品店买包装礼物的丝带，小丁丁需要60厘米长的丝带，小巧需要40厘米长的丝带，请问他们一共要买多长的丝带？

合起来（ ）cm

60cm+40cm=100cm

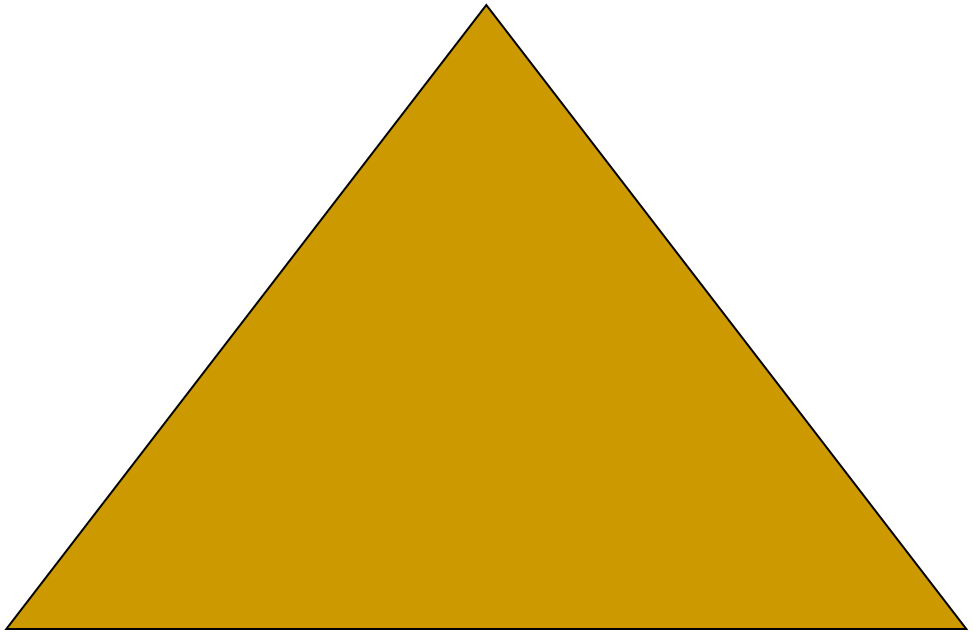

下面的图形由几条线段组成？

三角形有（ 3 ）条线段

以上内容仅为本文档的试下载部分，为可阅读页数的一半内容。如要下载或阅读全文，请访问：https://d.book118.com/638031140055006111